# Module 1

## Interpreting Graphs without Labels or Scales

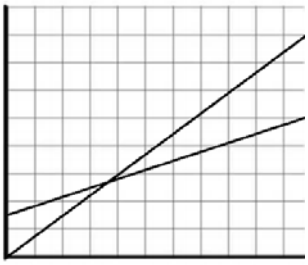

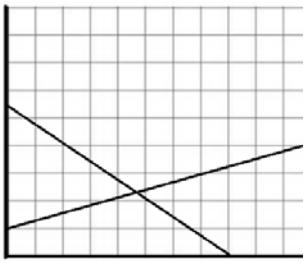

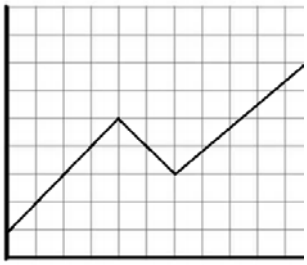

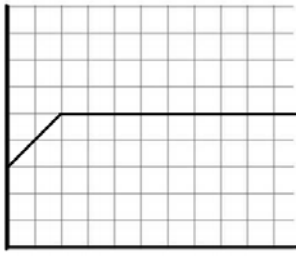

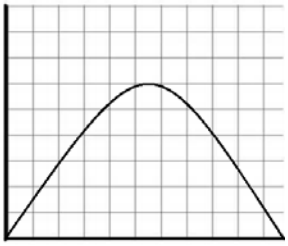

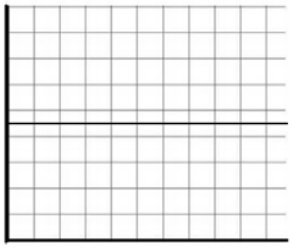

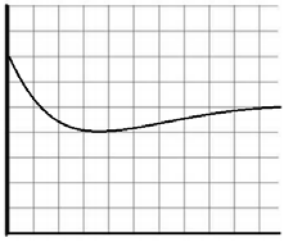

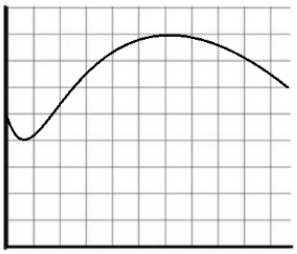

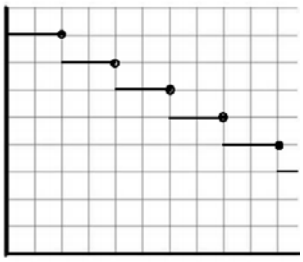

What kind of situation would result in the graph below? Make up a story that could explain the following graph. What units and numbers would you put on each axis to match your story?